Name

Datum

Schwungübungen

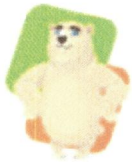

Spure die Zahlen nach

Viel Erfolg!

0

1

2

3

4

5

6

7

8

9

1 2 3 4 5 6 7 8 9 10

Male die Zahlen in der richtigen Farbe aus, wie oben angegeben.

8 7 3

2

1 9 10

5

9 6 3

4 10 4

2

1

6

8 7 5

© www.kinder-malvorlagen.com

ZAHLEN ERKENNEN

Kreise die Zahlen bunt ein. 1 - rot, 2 - grün, 3 - rosa, 4 - gelb, 5 - hellblau

3 4 1 2 5 2 1 5 2 1 2

3 1 4 1 4 4 5 4 5

1 5 5 2 3

3 3 2 3 2

4 1 4 4

1 1 4 2 1

3 5 3 2

2 1 1 3 3 2

3 2 1 5 3 4 1 4

2 4 1 5 2

4 3 5 3 1 5 1 3

	2		4	5	6		8		10
1		3	4		6	7	8	9	
	2		4	5		7		9	10
1		3			6	7	8		10
	2		4	5		7		9	
1		3		5	6		8	9	
1	2		4		6		8		10
	2		4		6	7		9	
1		3		5		7	8		10

Vorschule

Wie viele Fische siehst Du? Male einen Kreis um die richtige Zahl.

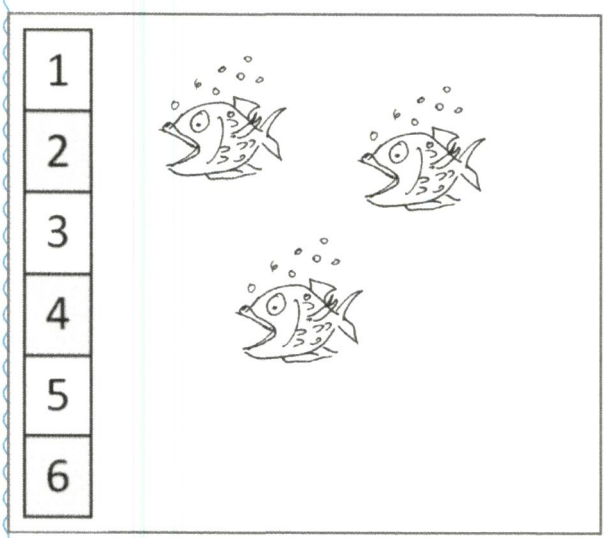

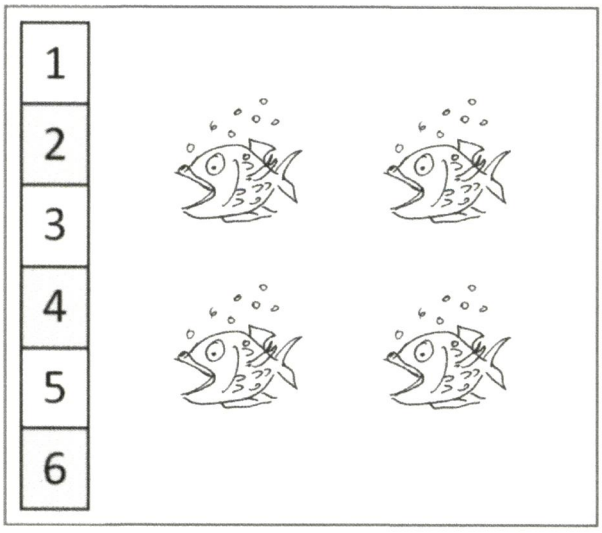

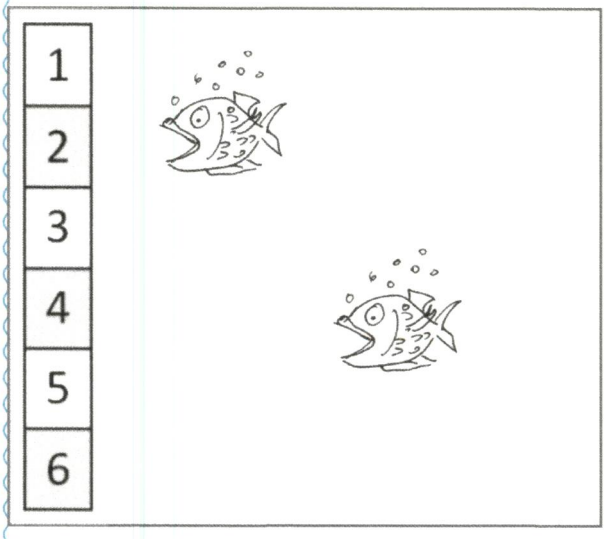

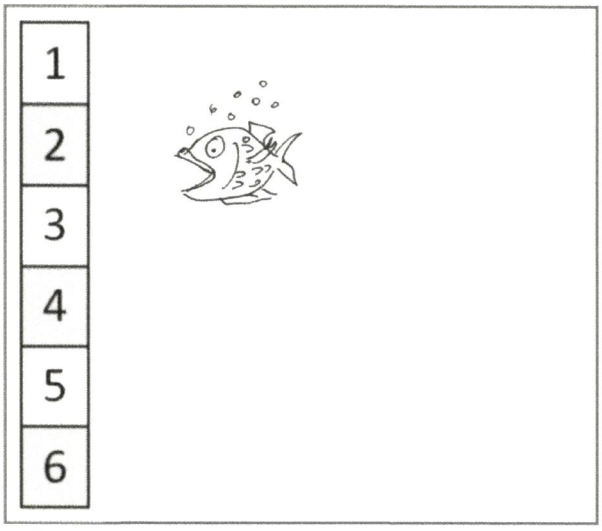

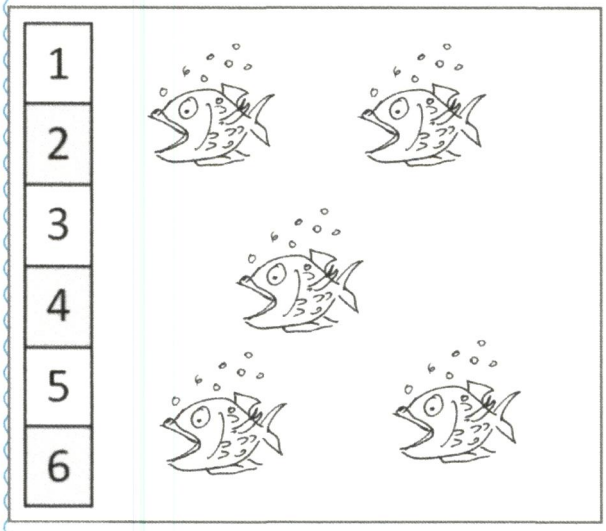

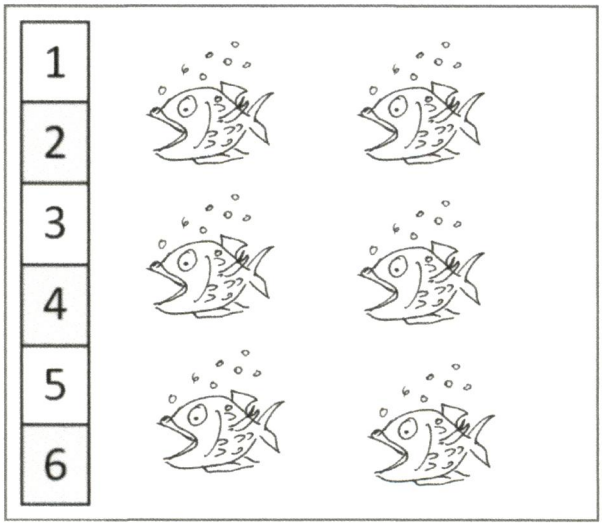

© www.grundschulkoenig.de

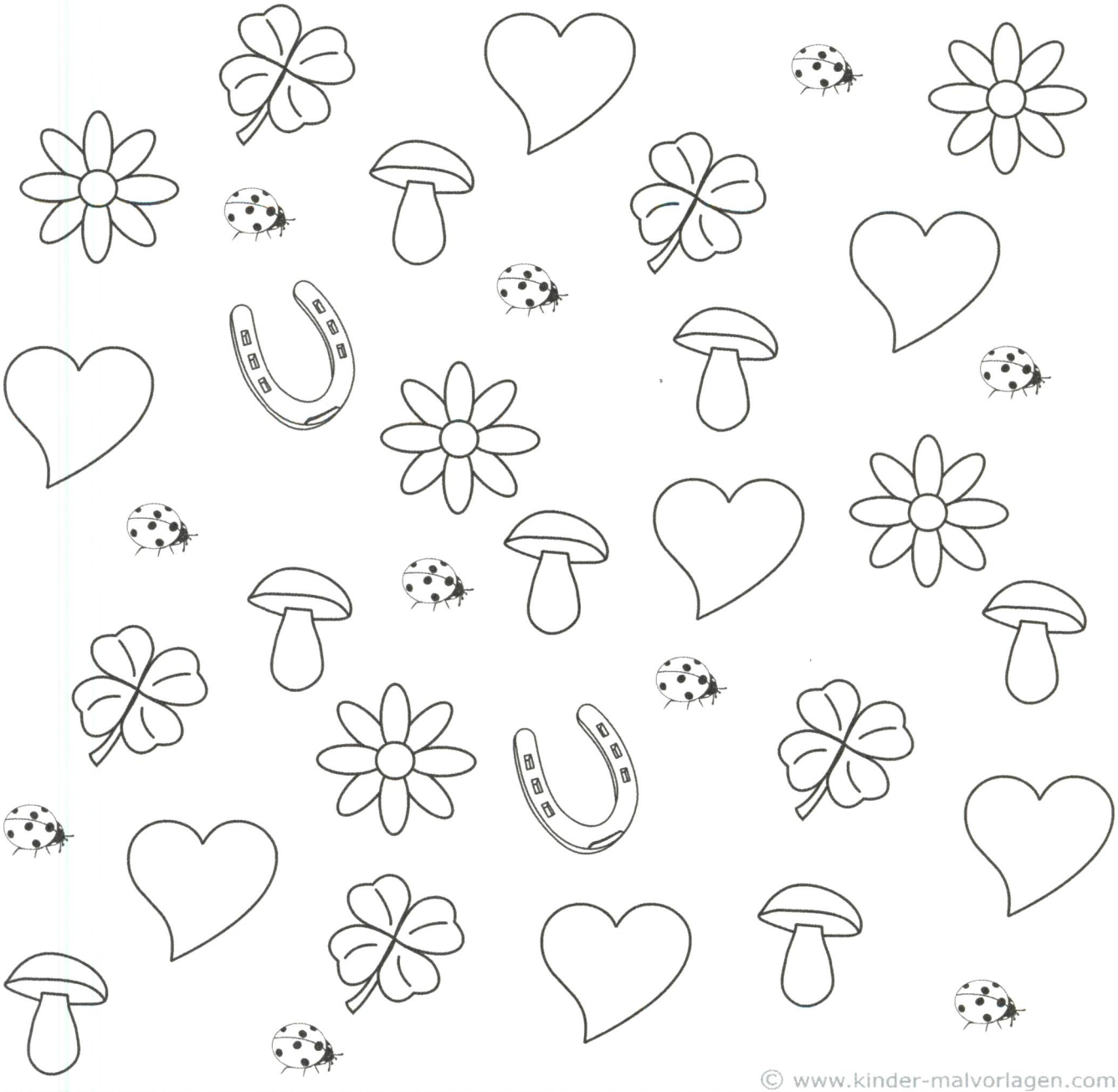

© www.kinder-malvorlagen.com

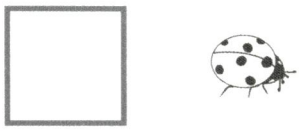

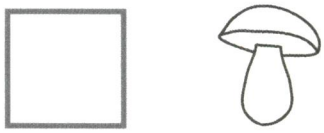

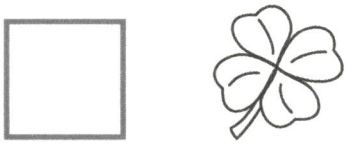

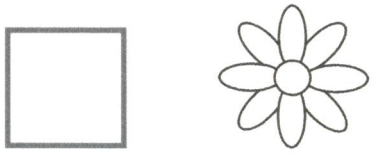

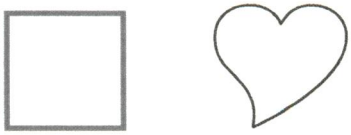

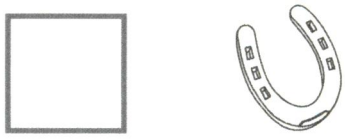

Schreibe die richtige Anzahl in die Kästchen.

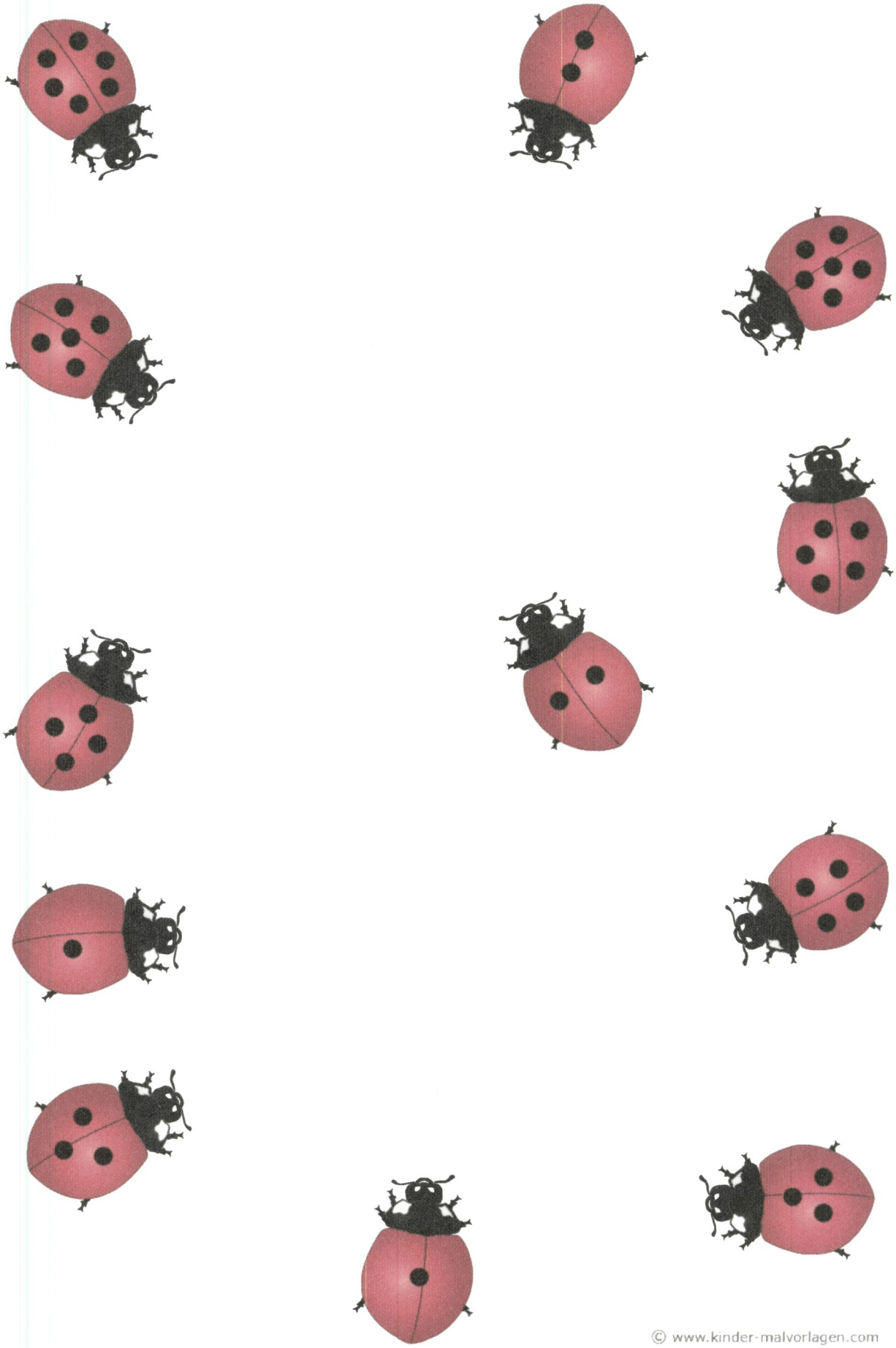

Hilf den Marienkäfern ihren Partner mit der gleichen Anzahl Punkte zu finden und verbinde beide mit einer Linie!

© www.kinder-malvorlagen.com

Hilf den Marienkäfern ihren Partner mit der gleichen Anzahl Punkte zu finden!
Schreibe die Zahl seiner Punkte in die Sprechblase.

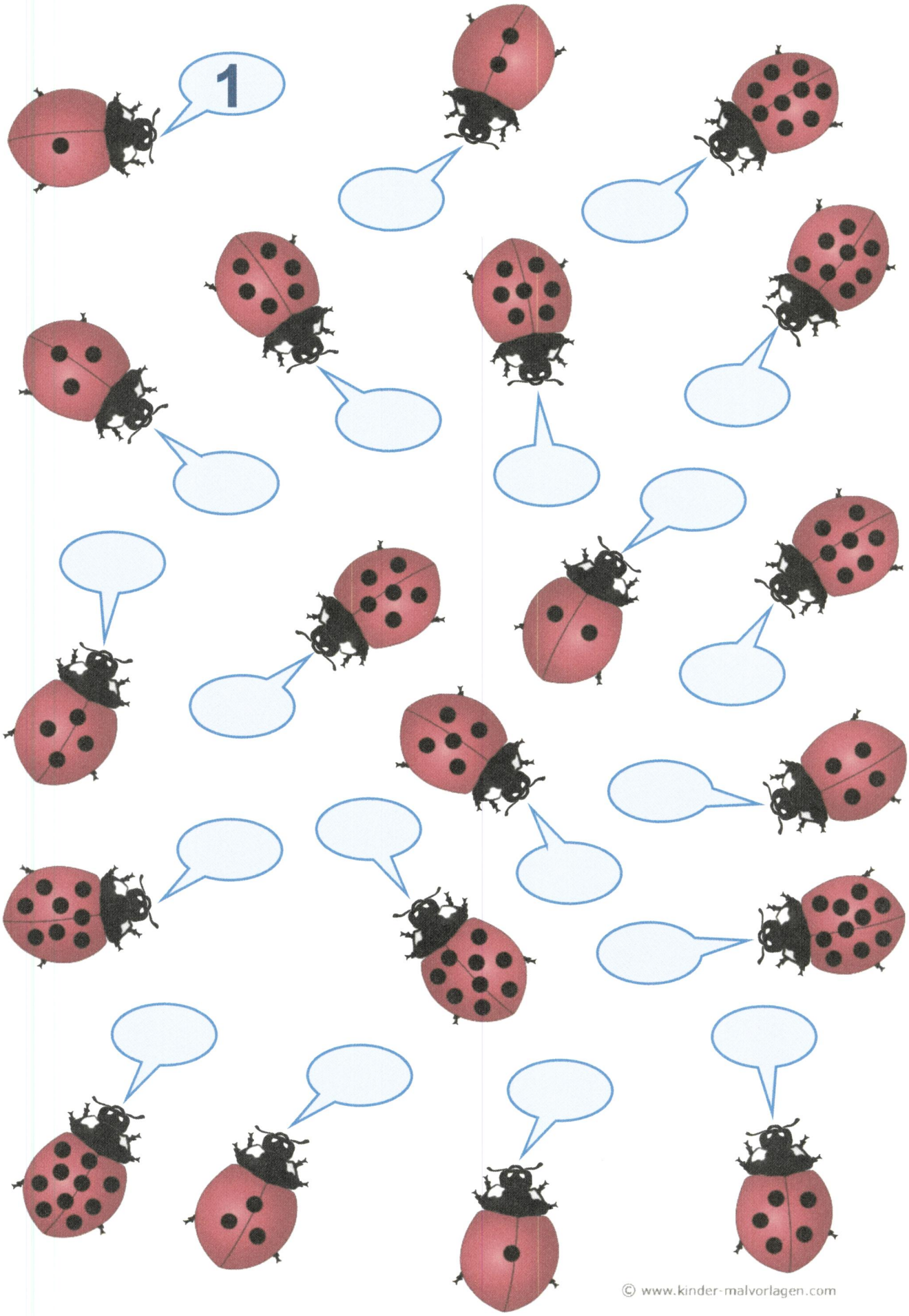

© www.kinder-malvorlagen.com

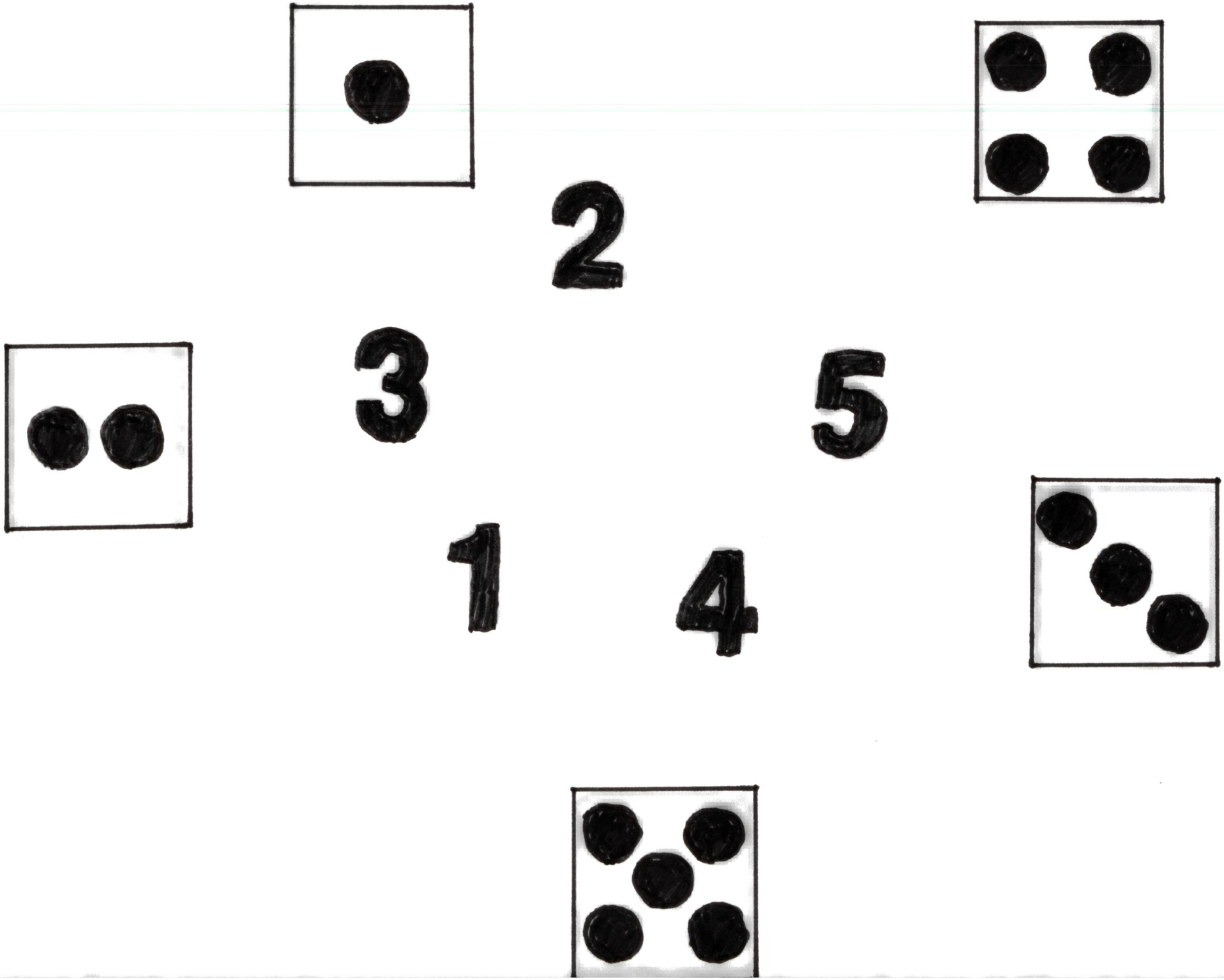
2
3
5
1
4

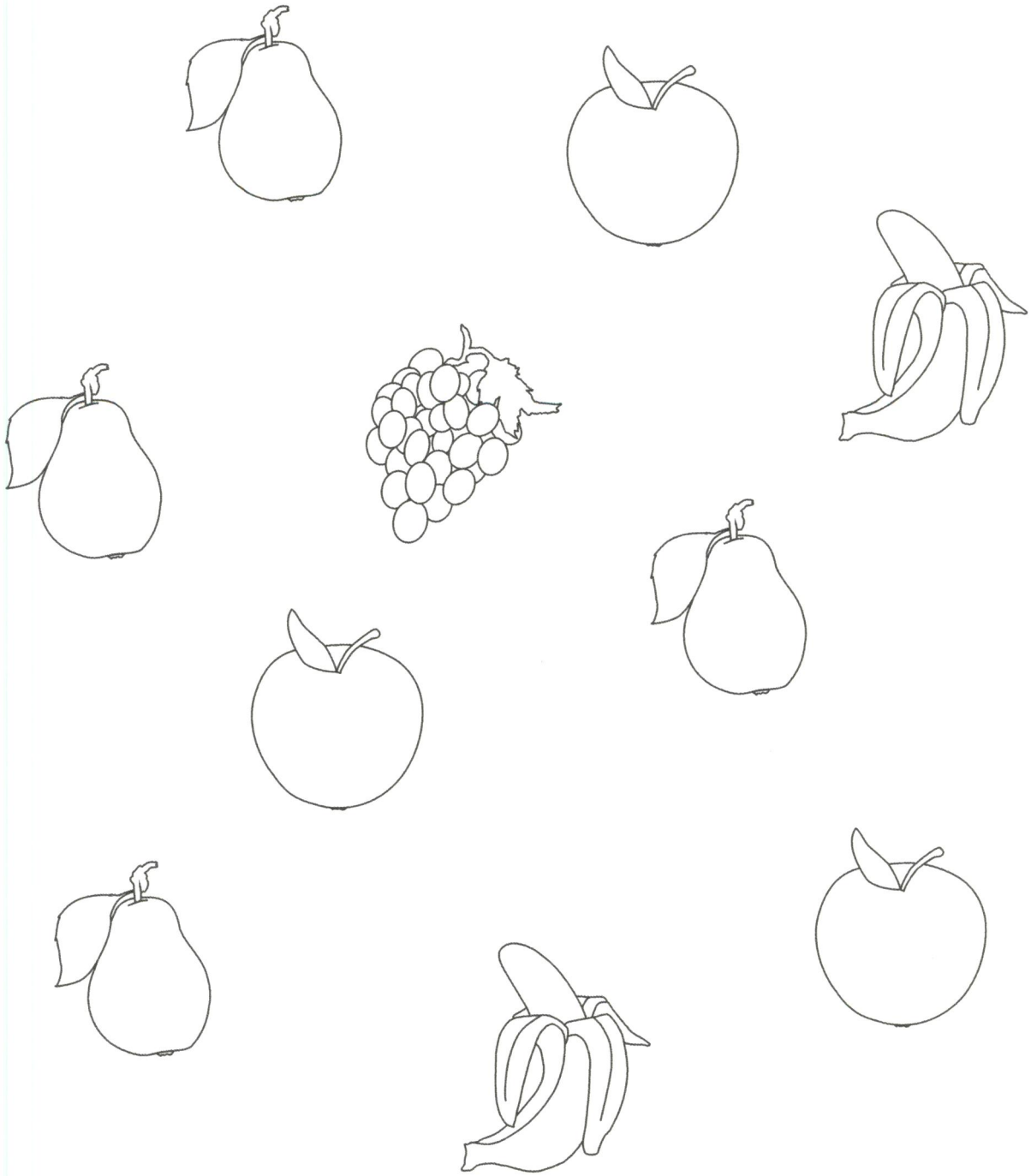

© www.kinder-malvorlagen.com

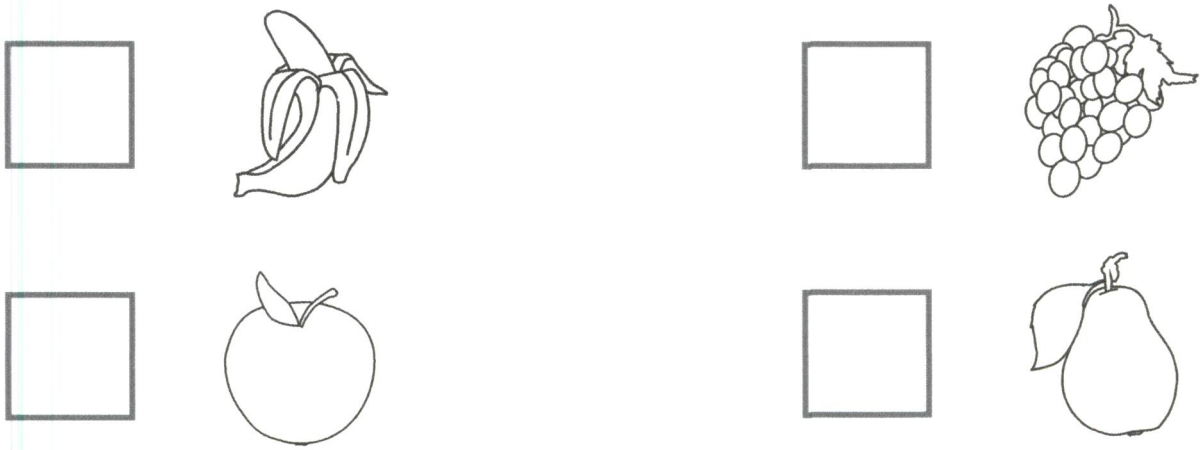

Schreibe die richtige Anzahl in die Kästchen.

Vorschule

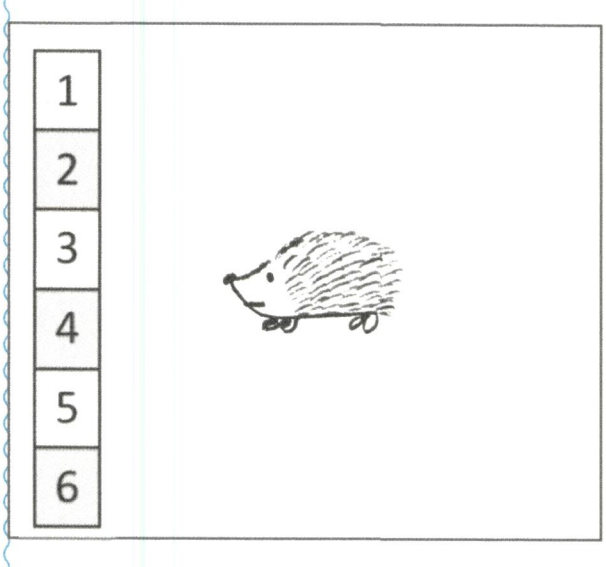

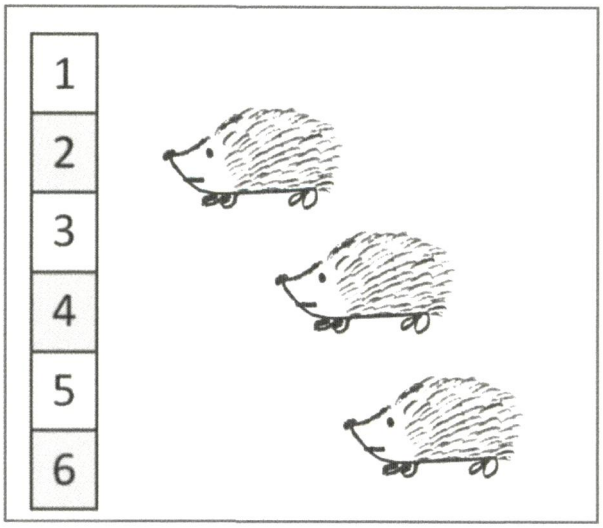

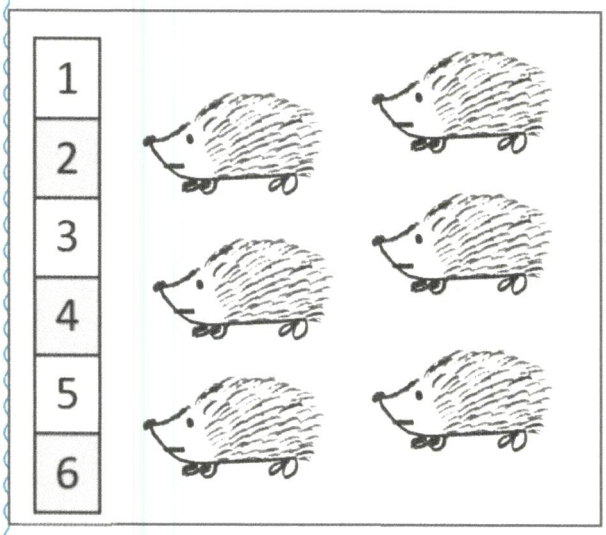

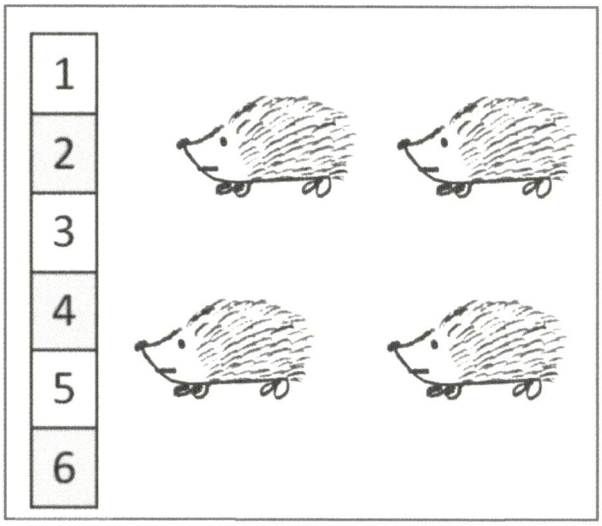

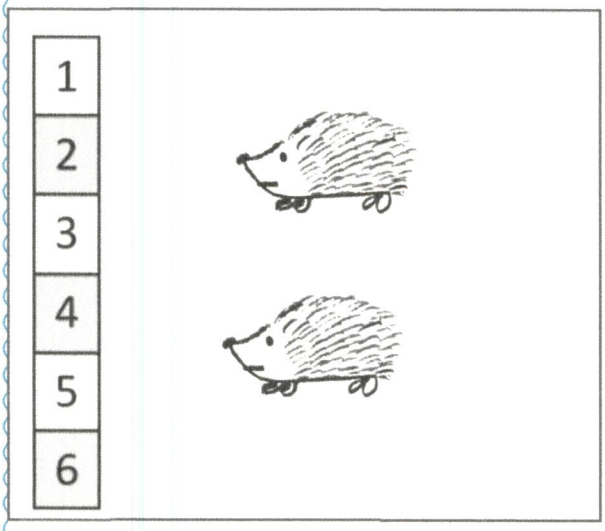

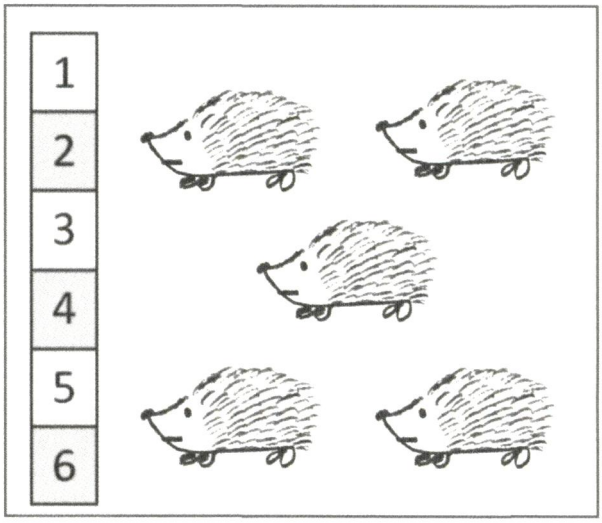

Wie viele Igel siehst Du? Male einen Kreis um die richtige Zahl. 3

© www.grundschulkoenig.de

Wie viele?

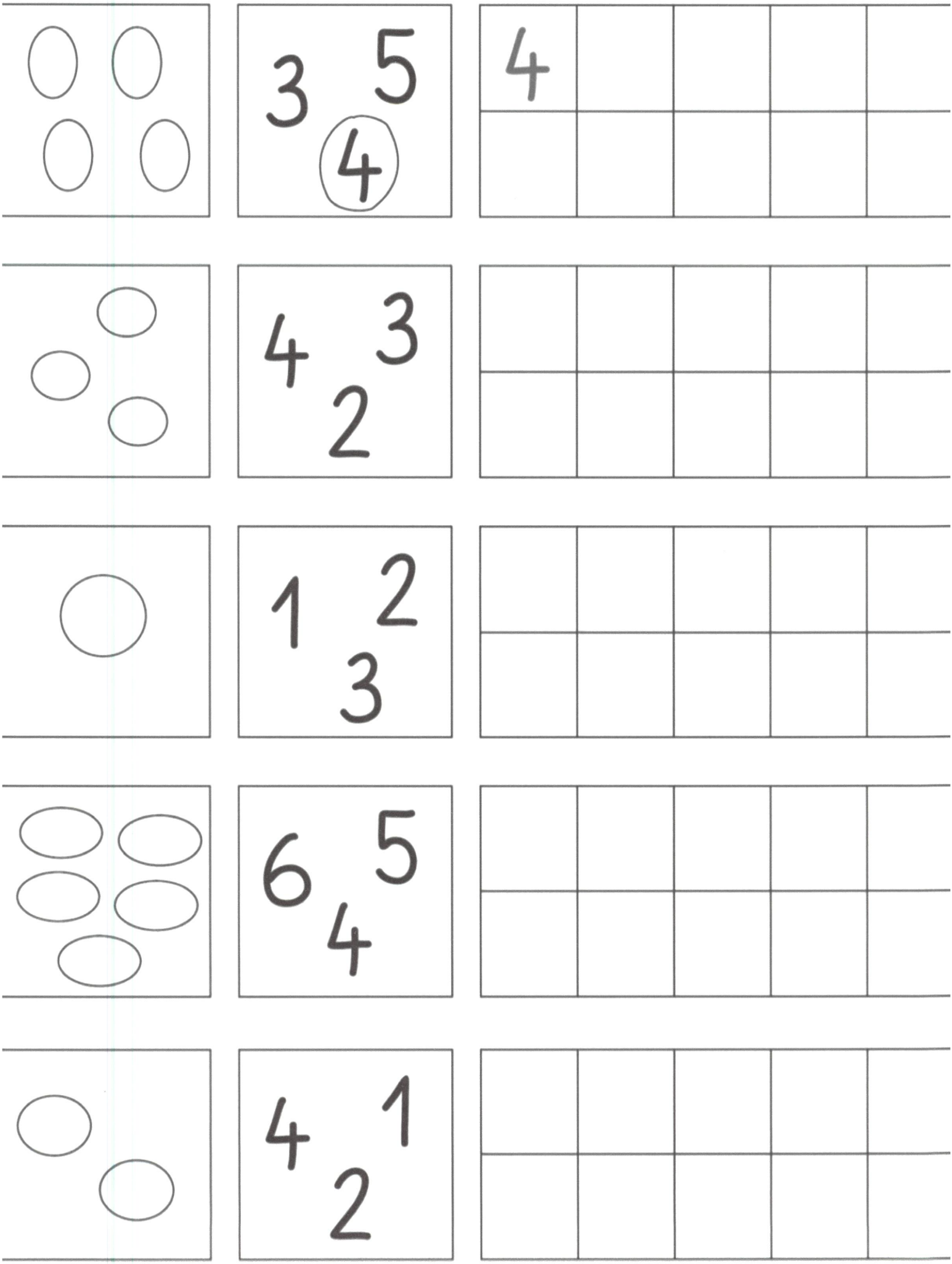

Mengen

Verbinde die dargestellte Menge mit der richtigen Zahl!

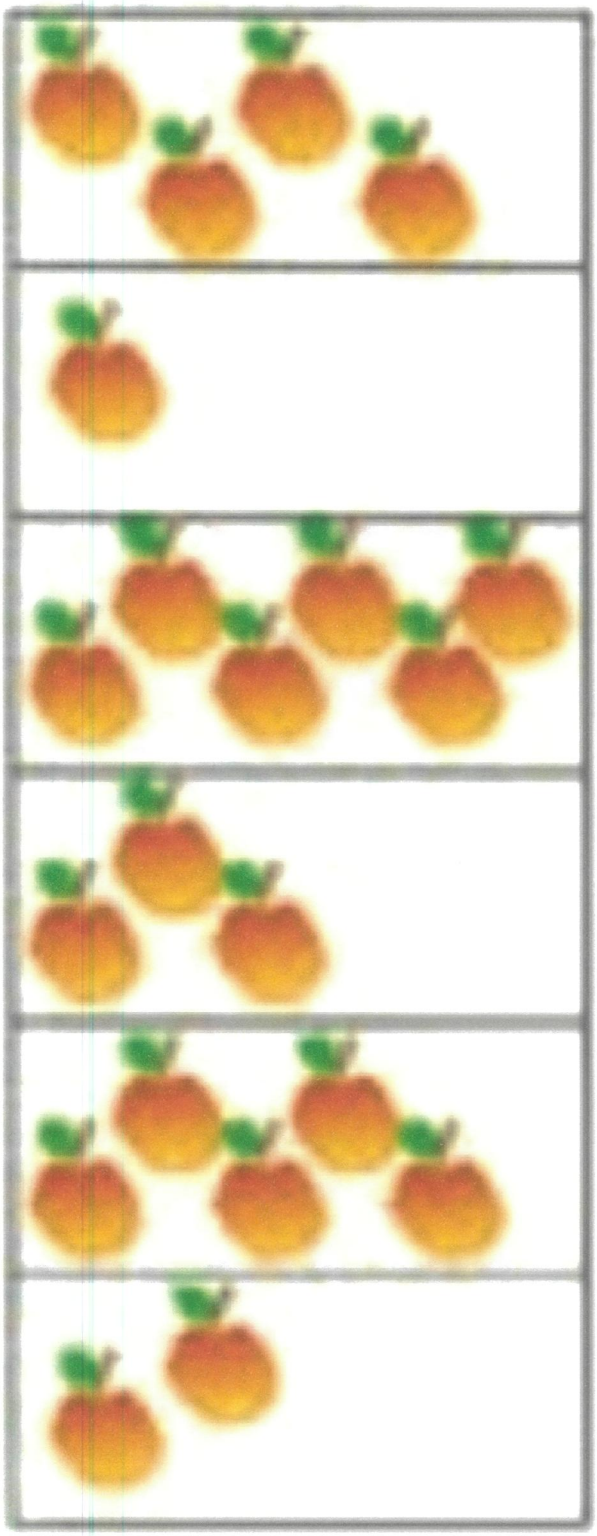

5
3
2
1
4
6

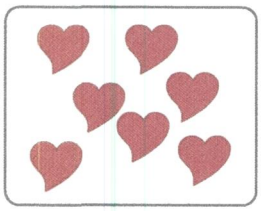

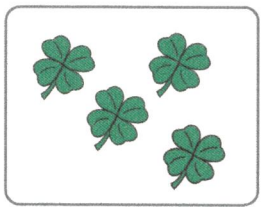

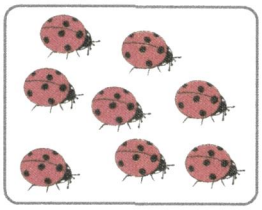

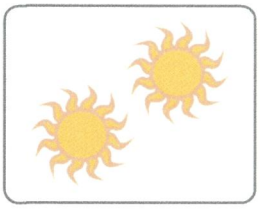

Schreibe in die kleinen Kästchen die Anzahl der vorhandenen Dinge.

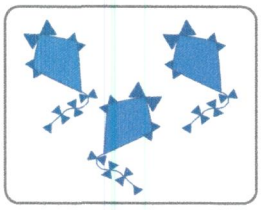

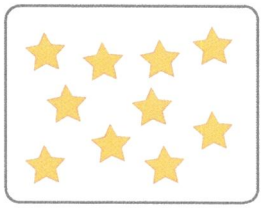

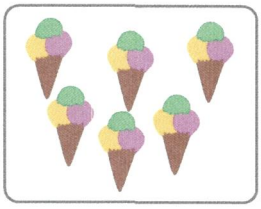

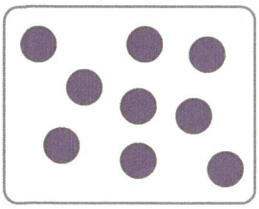

© www.kinder-malvorlagen.com

ZAHLZERLEGUNG BIS 10

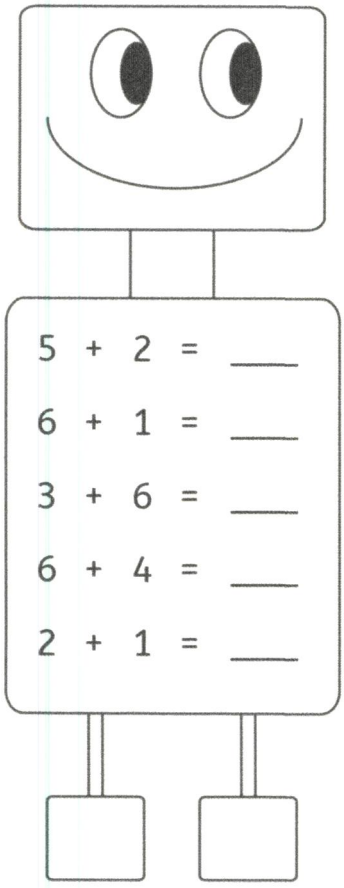

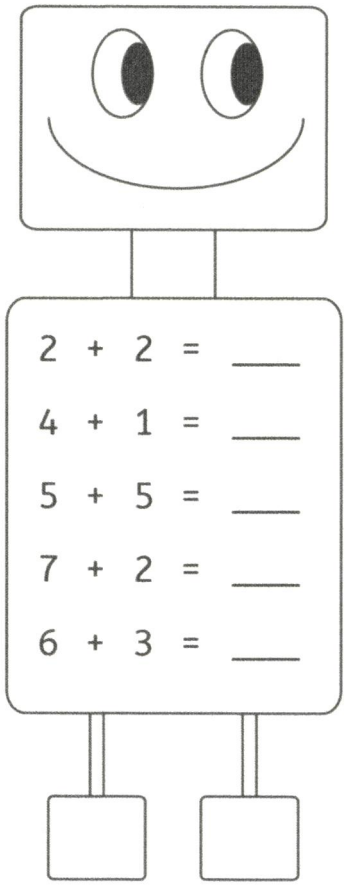

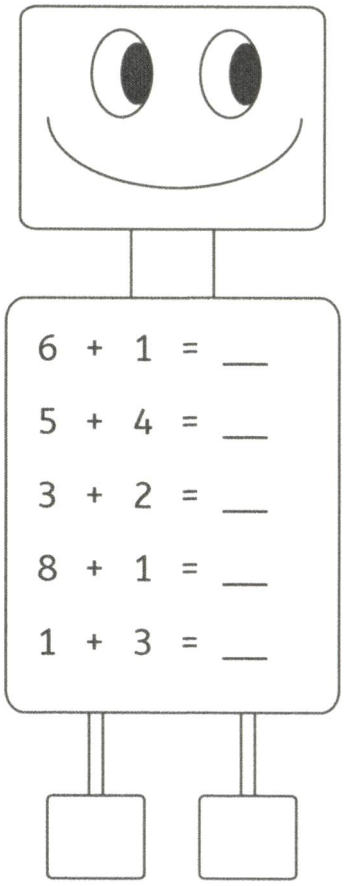

www.abcund123.de
Aufgaben generiert mit Worksheet Crafter